Dr Fog Presents

Year Five Mental Arithmetic Test 3 (end of week 5 and 6)

5 Seconds Per Question

1. Write the number eight thousand one hundred and six in figures.

2. Look at the number sentence on your sheet. Write the correct value in the missing box.

2

$\square + 32 = 62$

3. Multiply seventy by ten.

4.

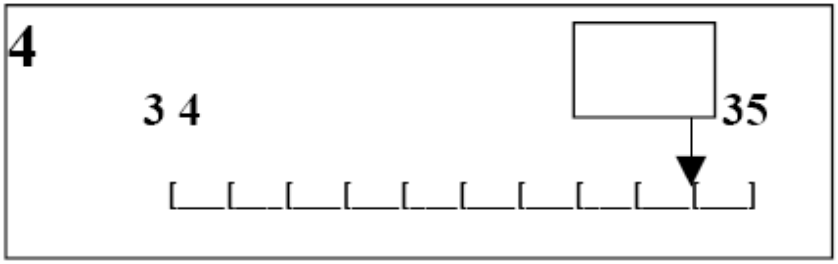

Below is a scale. What is the number shown by the arrow?

5. It is 494 miles from London to Nice. Round this distance to the nearest ten miles.

10 second response time

6. Look at the numbers below. Write the number which is exactly divisible by ten.

501	150
502	1001

7. Write down the smallest of the five numbers below.

7	7060	1920		6070
		1670	6170	

8. What fraction of one pound is twenty pence?

9. Write in grams 0.6 kg.

10. An apple cost 18 pence. An orange costs 7 pence. How much are they altogether?

11. Look at the temperatures in the box. Write down the lowest temperature.

11	**-4^{0}C**		**-2^{0}C**	**3^{0}C**
		-5^{0}C		**5^{0}C**

12. What must I add to 54 to make 93?

13. What is double 38?

14.

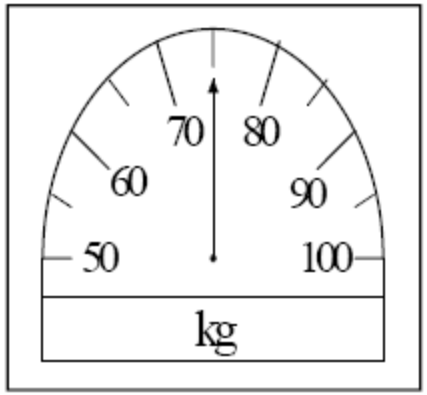

Look at the scale below. What weight is the arrow pointing to?

15. What is 14 multiplied by 5?

15 second response

16. How many minutes are there in 1 ½ hours?

17.

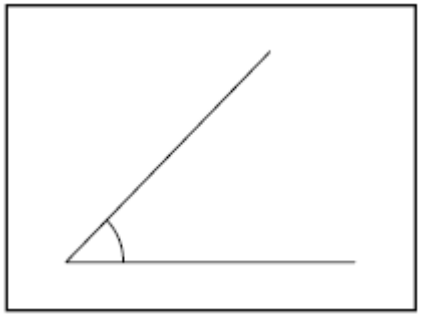

Look at the drawing on your answer sheet. Estimate the size of the angle.

18. A jigsaw costs 65p. How many can you buy for £2?

19. A rectangle is 5cm long and 4 cm wide. What is its perimeter.

20. How many millilitres are equivalent to 5 litres?

Test Complete!

- Now exchange your papers.

1) **8106**
2) **30**
3) **700**
4) **34.9**
5) **490**
6) **150**
7) **1670**
8) **1/5 or 0.2**
9) **600 g**
10) **25p**
11) **- 5 ° c**
12) **39**
13) **76**
14) **75 kg**
15) **70**
16) **90 mins**
17) **43, 44, 45, 46, 47 degrees**
18) **3**
19) **18 cm**
20) **5000 ml**

Where Can I Find More Resources Like This?

- You can now visit my teaching resource website at http://www.DrFog.co.uk

- You can click here to search for more of my teaching resources.

- Click here to visit my TES shop!